J Electrical circuits

Transition quiz

1

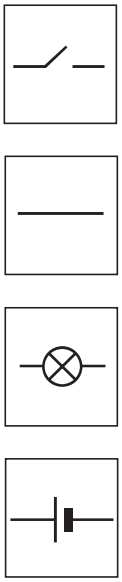

Draw a line between each name and its correct symbol.

a battery or cell

b bulb or lamp

c switch

d wire

2

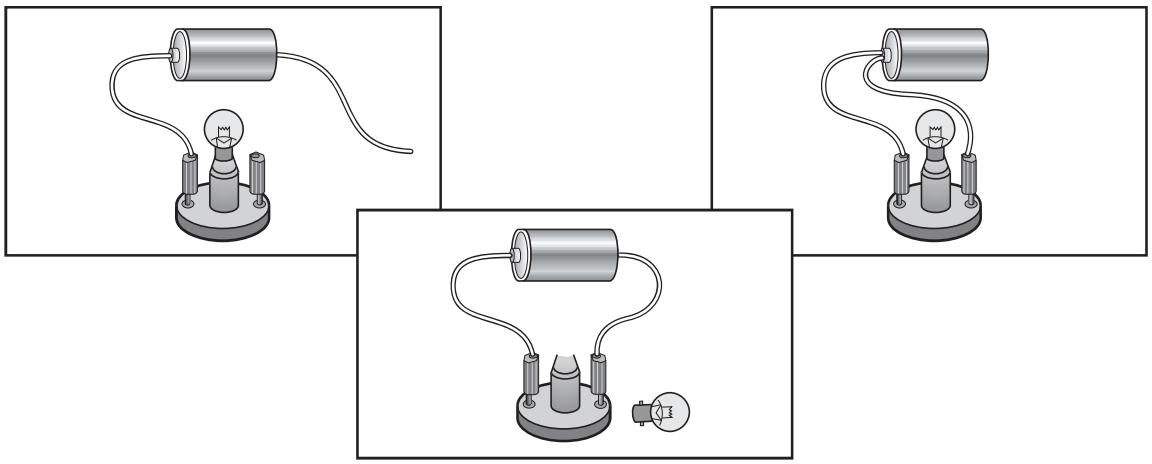

Look at these circuits. None of lamps will work. Circle where the fault is in each circuit.

© Harcourt Education Ltd 2003 *Catalyst 1*
This worksheet may have been altered from the original on the CD-ROM.

J Electrical circuits

Transition worksheet

1

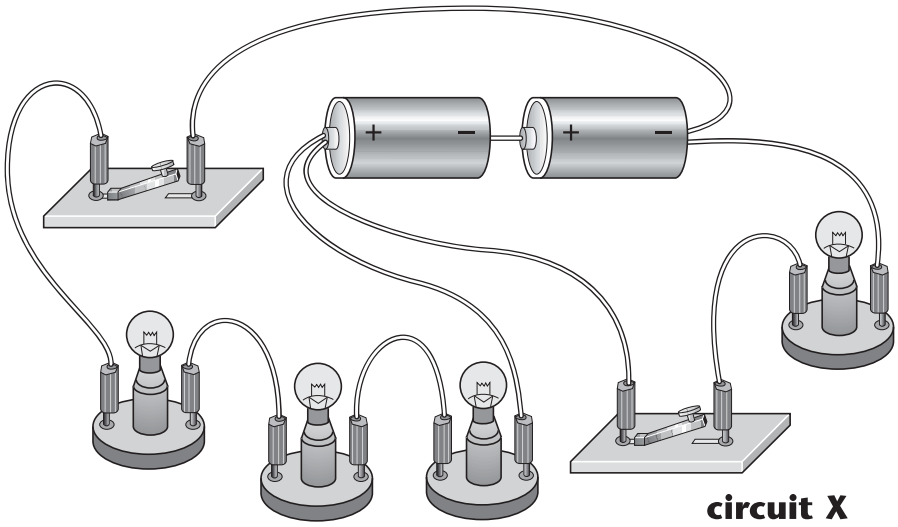

Circuit X is shown below.

circuit X

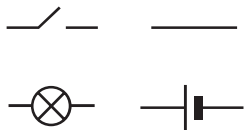

Redraw circuit X using these symbols.

2

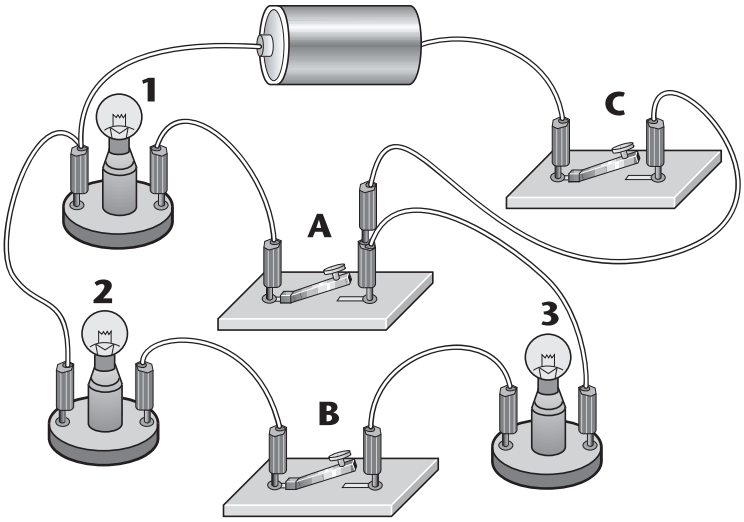

Look at this circuit.

a Which lamp or lamps will light when you close switches **B** and **C**? ..... .

b Which switch or switches do you need to close to make lamp **1** light? ..... .

c Which lamps will light if you close only switch **C**? ..... .

© Harcourt Education Ltd 2003 *Catalyst 1*
This worksheet may have been altered from the original on the CD-ROM.